САБИРАЊЕ И ОДУЗИМАЊЕ ДО 5

1.Погледај слике , израчунај и доцртај:

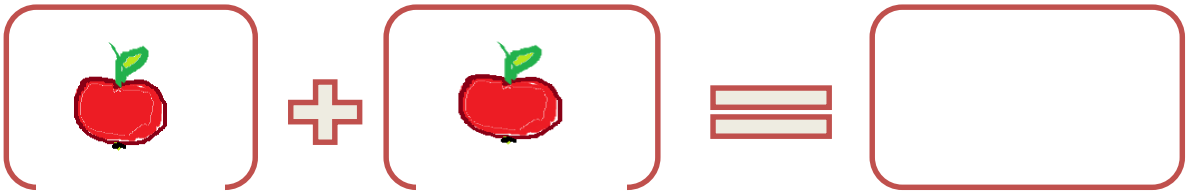

_____ + _____ = _____

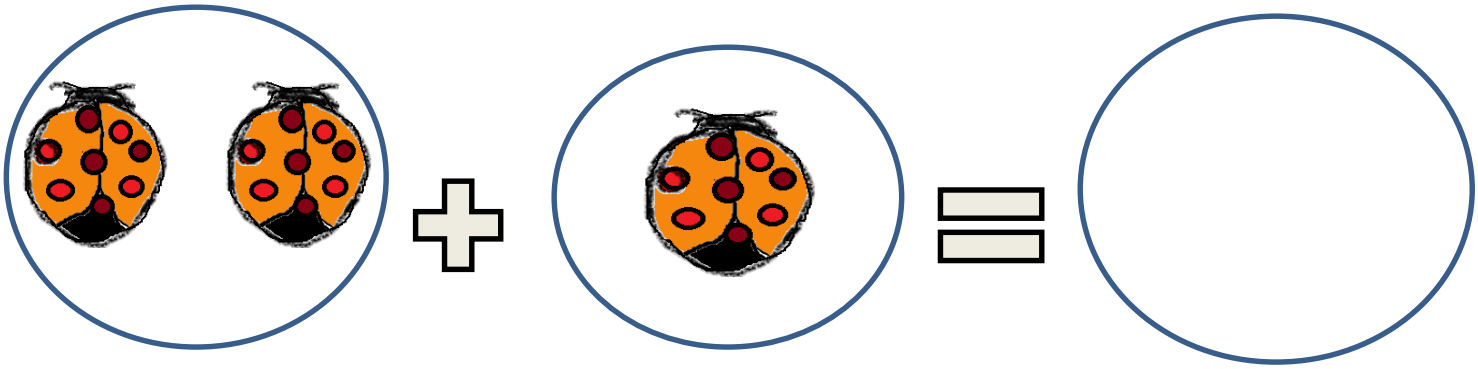

_____ + _____ = _____

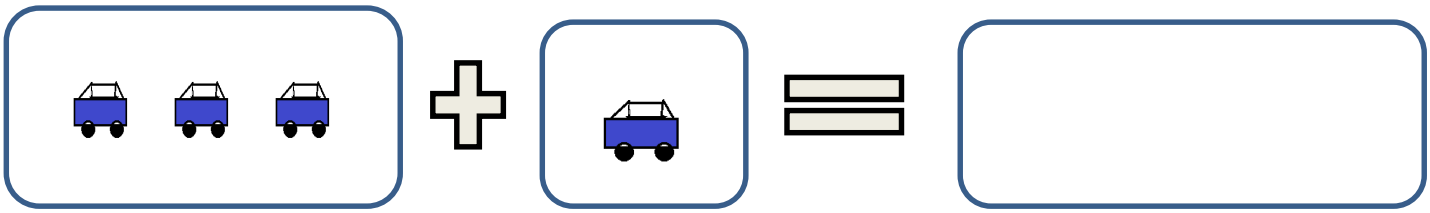

_____ + _____ = _____

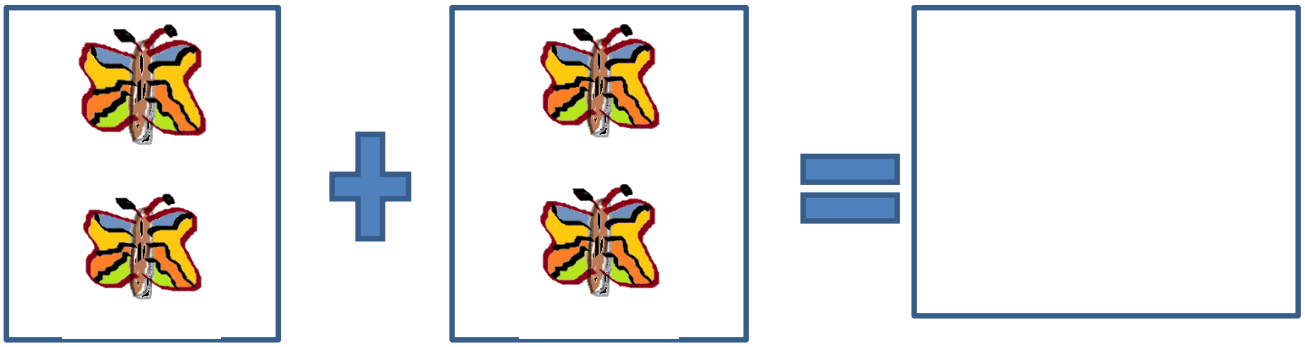

_____ + _____ = _____

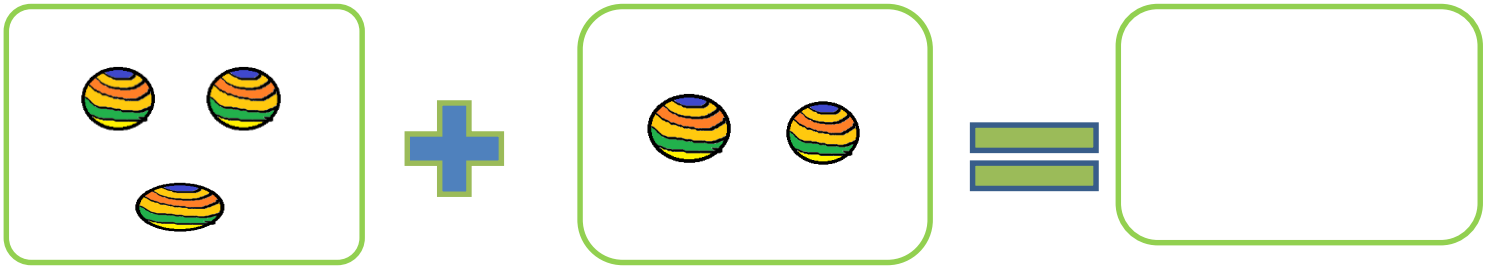

_____ + _____ = _____

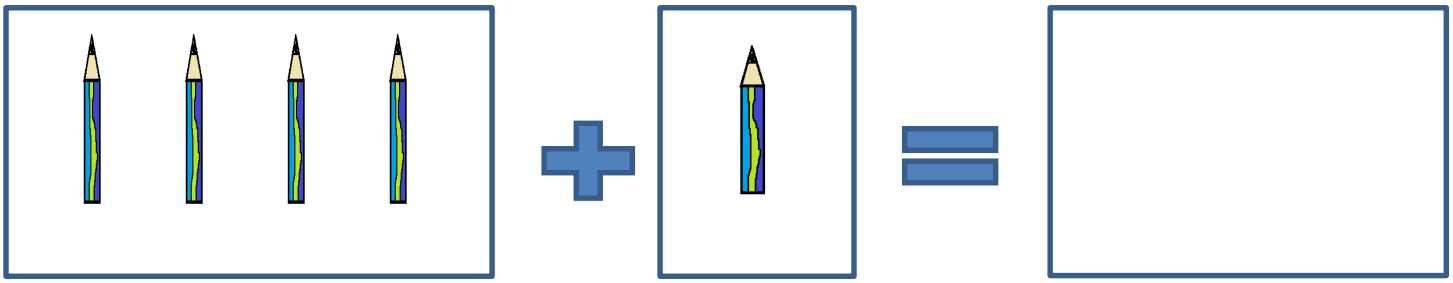

_____ + _____ = _____

Обој Смешка ако си успео да решиш задатке.

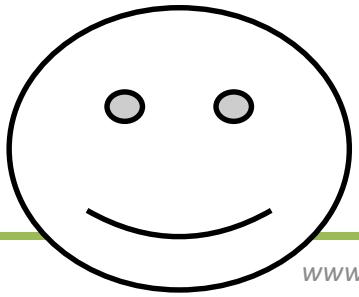

2. Посматрај слику и израчунај:

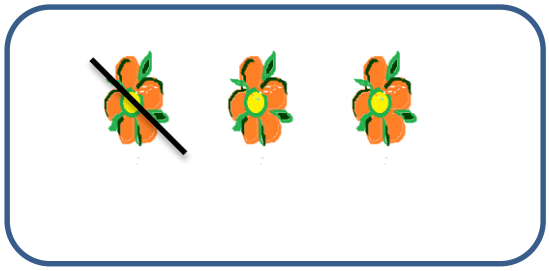

_____ - _____ = _____

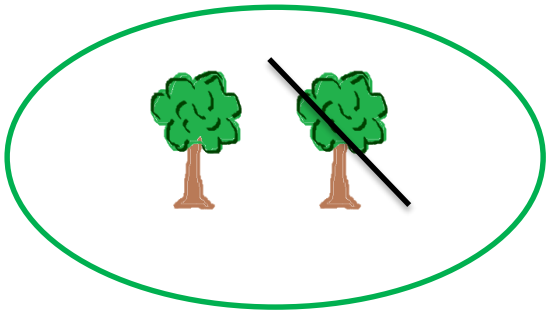

_____ - _____ = _____

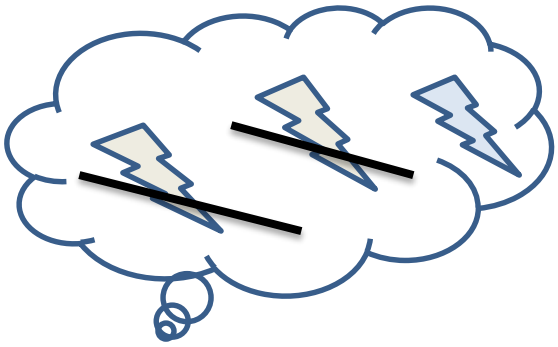

_____ - _____ = _____

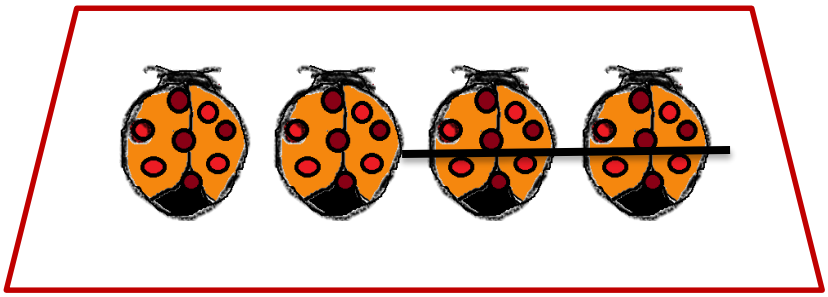

_____ - _____= _____

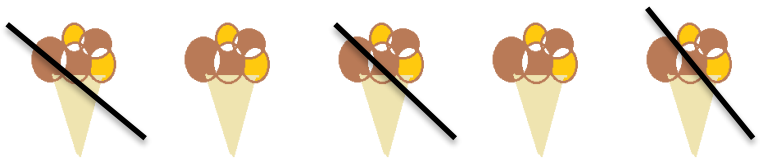

_____ - _____ =_____